Counting Objects

Name:

**Count the amount of each of the different objects.**

1) 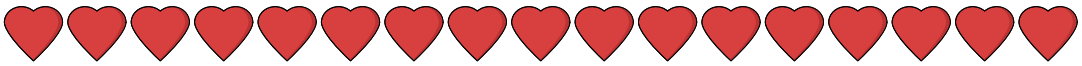

2) 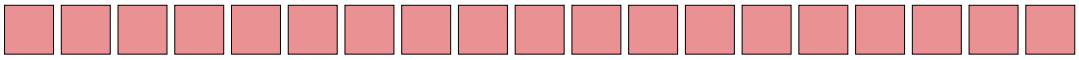

3) 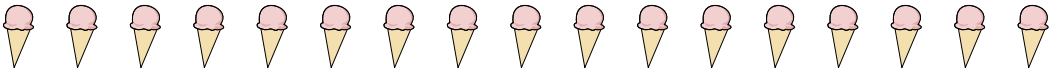

4) 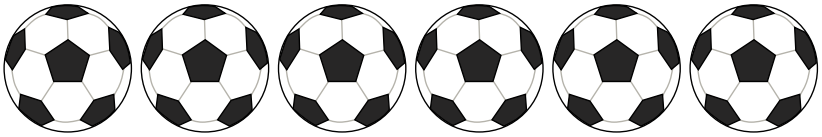

5) 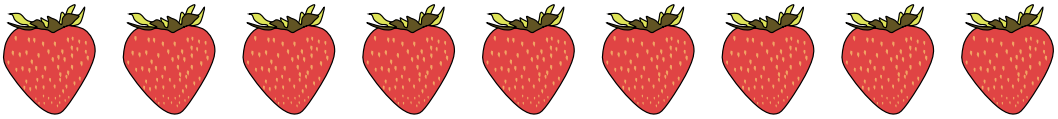

6) 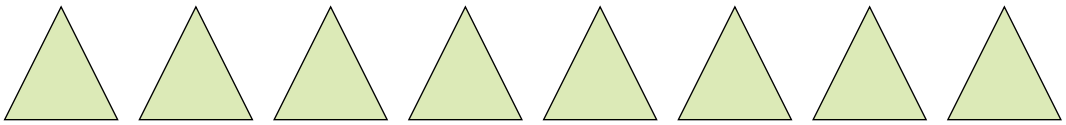

7) 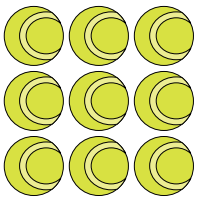

8) 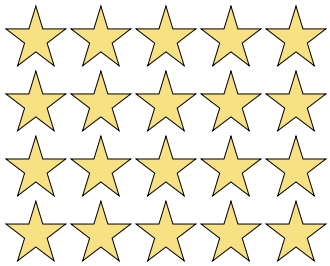

9) 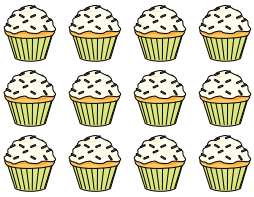

**Answers**

1. _____
2. _____
3. _____
4. _____
5. _____
6. _____
7. _____
8. _____
9. _____



| 1-9 | 89 | 78 | 67 | 56 | 44 | 33 | 22 | 11 | 0 |
|---|---|---|---|---|---|---|---|---|---|

Counting Objects

Name: **Answer Key**

**Count the amount of each of the different objects.**

1) 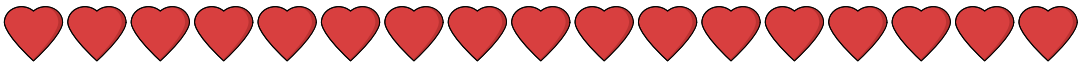

2) 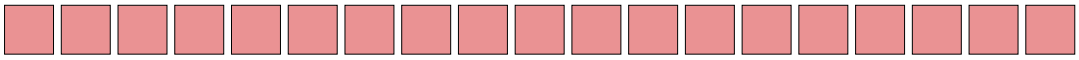

3) 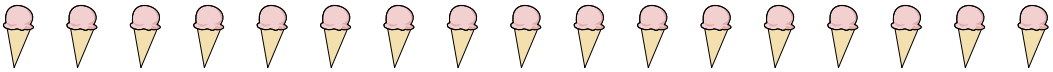

4) 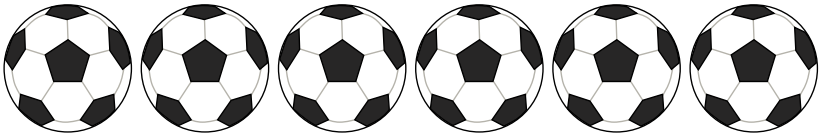

5) 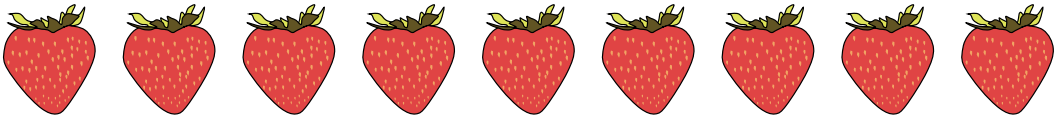

6) 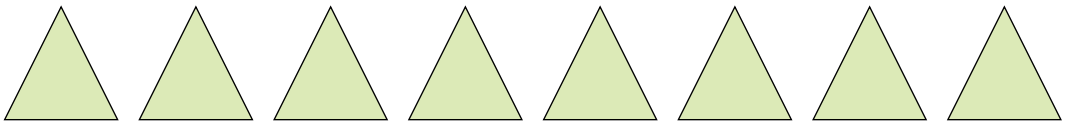

7) 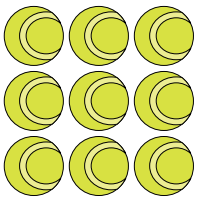

8) 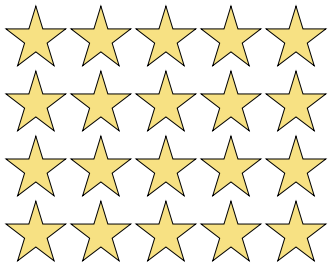

9) 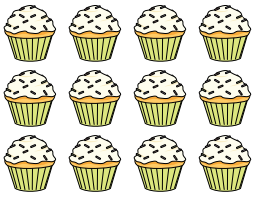

**Answers**

1. 17
2. 19
3. 17
4. 6
5. 9
6. 8
7. 9
8. 20
9. 12



| 1-9 | 89 | 78 | 67 | 56 | 44 | 33 | 22 | 11 | 0 |
|---|---|---|---|---|---|---|---|---|---|